Zähle jede Figur.

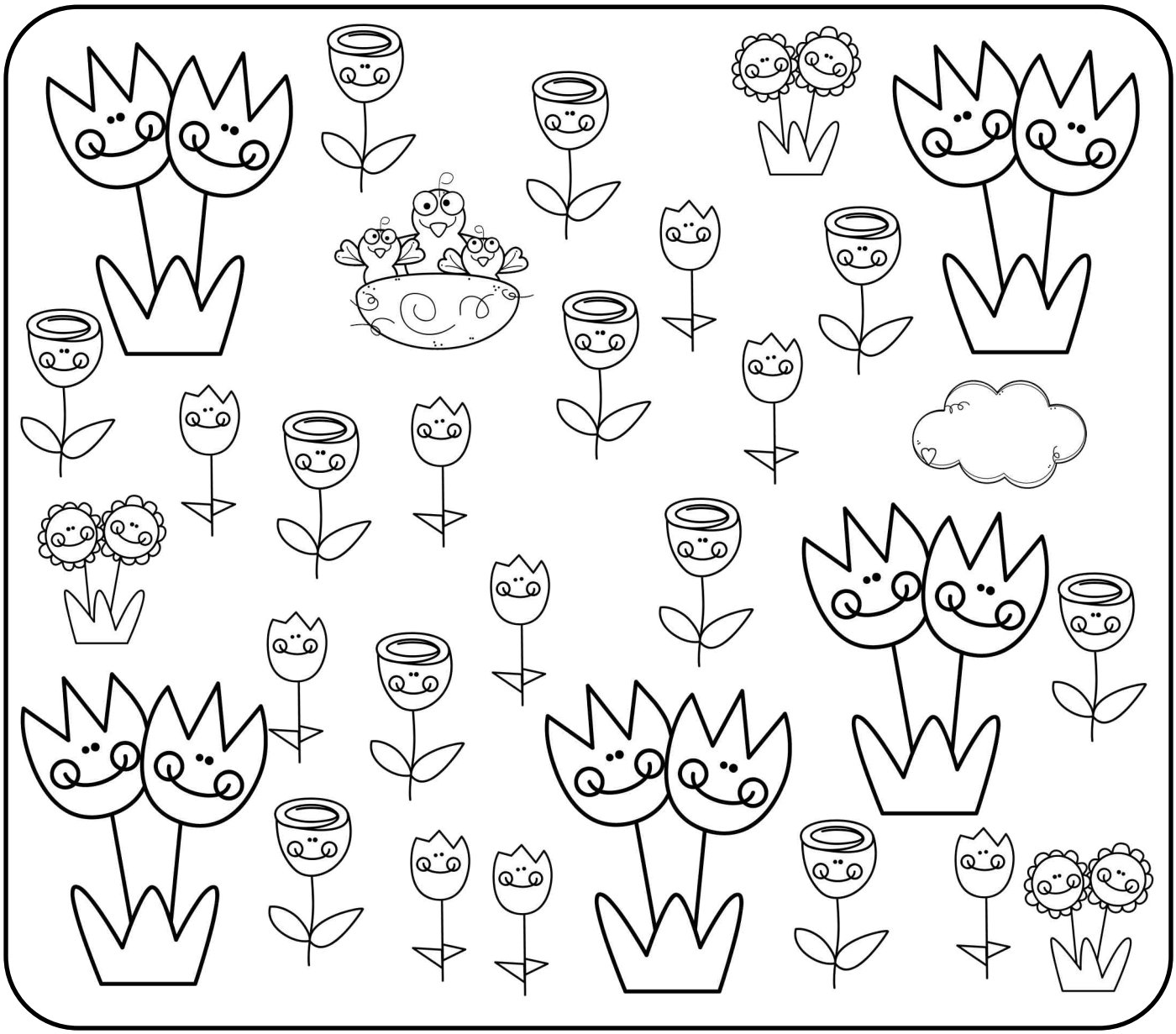

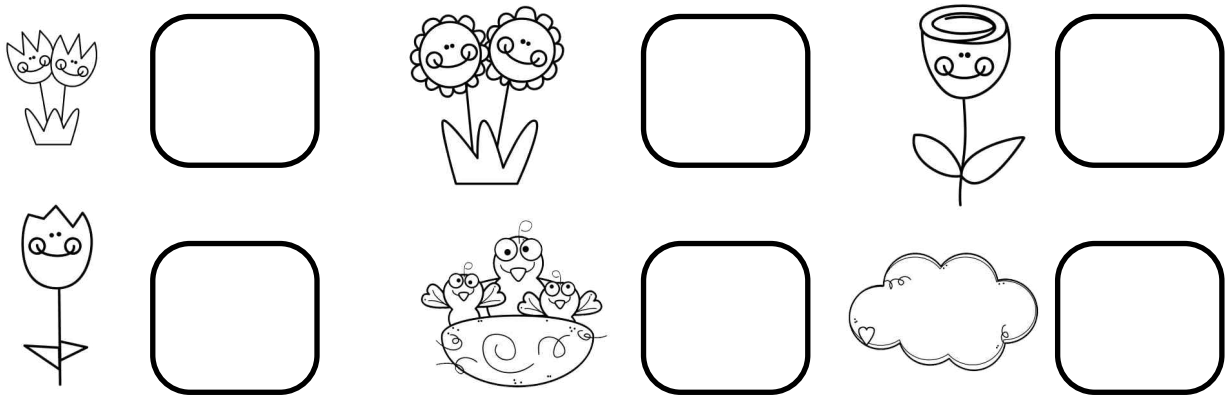

Schreibe die Zahl in das richtige Kästchen.

Welche Figur kommt am häufigsten vor?
Welche Figur kommt am wenigsten vor?
Gibt es Figuren, die gleich oft vorkommen?